Hana math Multiplication and division

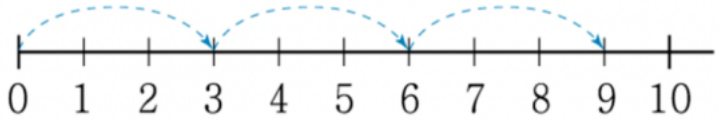

01 Fill in the blank

$3+3+3=\square$

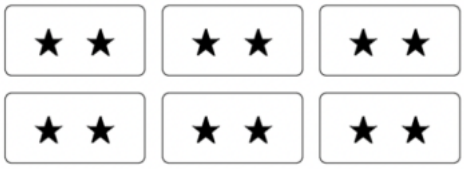

02 Work out the calculation

$2\times6=\square$

03 6 students have 4 pencils each.
How many pencils do the students have altogether?

04 Circle the correct number.

$5\times\square=45$

(5, 6, 7, 8, 9)

05 write the missing numbers.

×	1	2	3	4	5
2	2	4			10

06 write the missing number.

$3 \times 7 = \square \times 3$

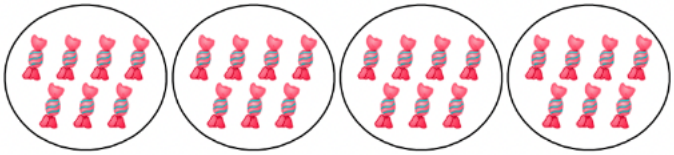

07 write the missing numbers

$7 \times \square = \square$

08 write the missing number.

$8 \times 3 = (8 \times \square) + 8$

09 $3 \times \square = 24$

10 How many legs do 7 lions have In total?

11 adam drinks 3 cups of water per day. how many cups did he drink in a week?

12 $5 \times \square = 40$

01 9
02 12
03 24
04 9
05 6,8
06 7
07 4,28
08 2
09 8
10 28
11 21
12 8